Fractional Number Lines

Name:
Date:
Per:

Instructions:

Assuming the marks are equally spaced, what number corresponds to the point marked with the " ? ".

(a)

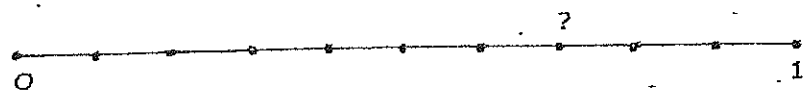

(b)

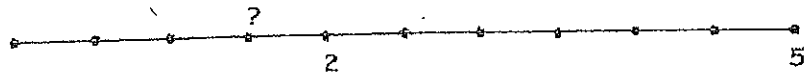

(c)

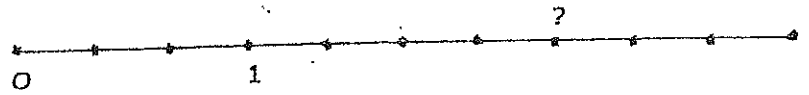

(d)

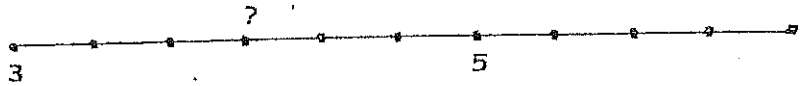

(e)

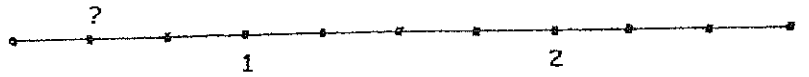

(f)

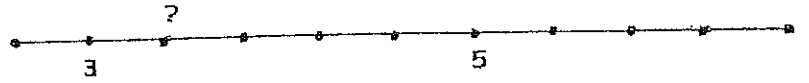

(g)

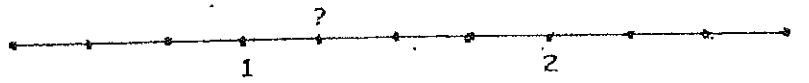

(h)

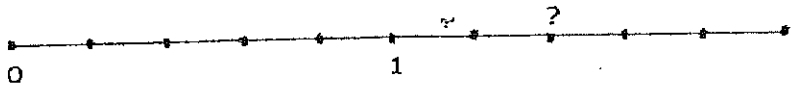

(i)

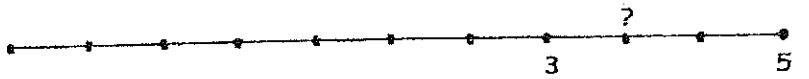

(j)

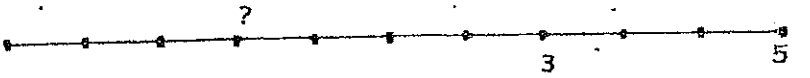

(k)

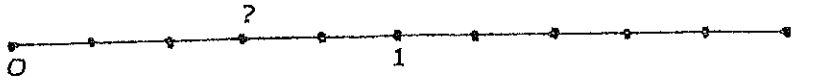

(l)

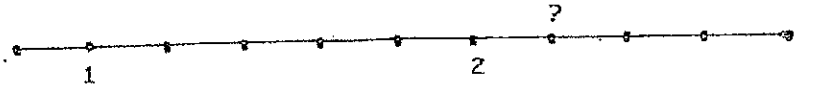